Estimating Distance (American) Name:

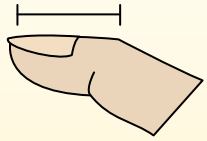

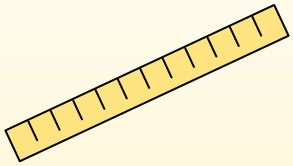

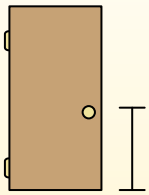

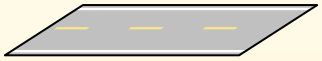

Determine which letter best represents the length / height.

Inch (in)	Foot (ft)	Yard (yd)	Mile (mi)
An inch is about the distance of the last joint of your finger.	A foot is 12 inches. The length of a ruler.	1 yard is the same as 3 feet. From the floor to a door knob is about 1 yard.	A mile is 5,280 feet. Most major roads are at least a mile long.

1)

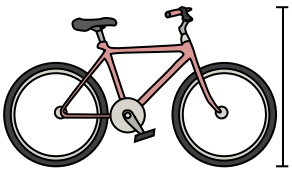

Bicycle
A. 3 inches
B. 10 inches
C. 1 yard
D. 3 yards

2)

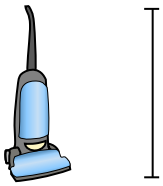

Vacuum
A. 11 inches
B. 4 feet
C. 3 yards
D. 1 foot

3)

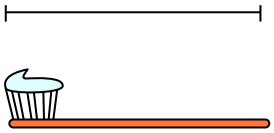

Toothbrush
A. 1 yard
B. 10 feet
C. 7 inches
D. 4 inches

4)

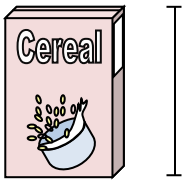

Cereal Box Height
A. 4 inches
B. 2 feet
C. 1 inch
D. 1 foot

5)

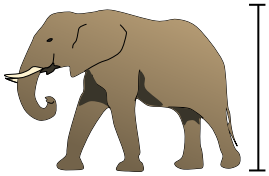

Elephant
A. 1 mile
B. 5 feet
C. 18 inches
D. 4 yards

6)

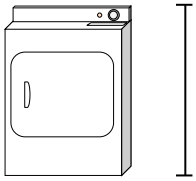

Clothes Dryer
A. 6 inches
B. 2 feet
C. 11 inches
D. 1 yard

7)

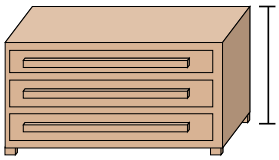

Dresser
A. 12 inches
B. 3 yards
C. 3 feet
D. 18 inches

8)

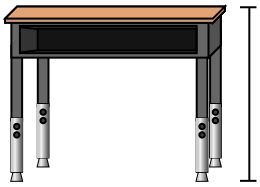

Desk
A. 6 inches
B. 11 inches
C. 2 feet
D. 2 yards

9)

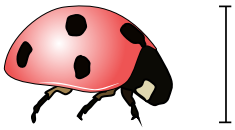

Bug
A. 3 yards
B. 3 inches
C. 1 foot
D. 1 inch

Answers

1. _____
2. _____
3. _____
4. _____
5. _____
6. _____
7. _____
8. _____
9. _____

1-9	89	78	67	56	44	33	22	11	0

Estimating Distance (American) Name: **Answer Key**

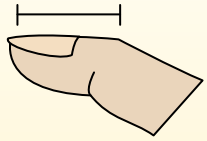

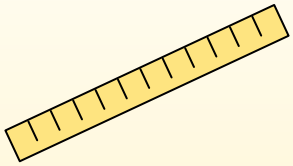

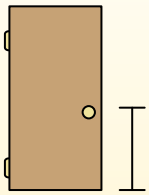

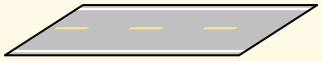

Determine which letter best represents the length / height.

Inch (in)	Foot (ft)	Yard (yd)	Mile (mi)
An inch is about the distance of the last joint of your finger.	A foot is 12 inches. The length of a ruler.	1 yard is the same as 3 feet. From the floor to a door knob is about 1 yard.	A mile is 5,280 feet. Most major roads are at least a mile long.

1)

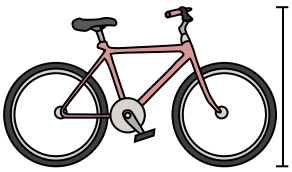

Bicycle
A. 3 inches
B. 10 inches
C. 1 yard
D. 3 yards

2)

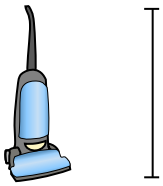

Vacuum
A. 11 inches
B. 4 feet
C. 3 yards
D. 1 foot

3)

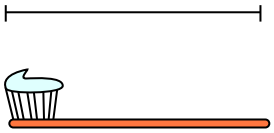

Toothbrush
A. 1 yard
B. 10 feet
C. 7 inches
D. 4 inches

4)

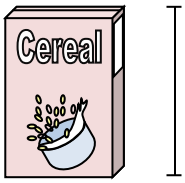

Cereal Box Height
A. 4 inches
B. 2 feet
C. 1 inch
D. 1 foot

5)

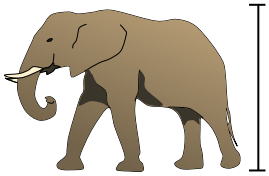

Elephant
A. 1 mile
B. 5 feet
C. 18 inches
D. 4 yards

6)

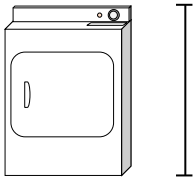

Clothes Dryer
A. 6 inches
B. 2 feet
C. 11 inches
D. 1 yard

7)

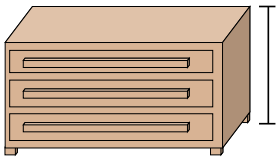

Dresser
A. 12 inches
B. 3 yards
C. 3 feet
D. 18 inches

8)

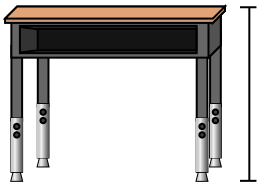

Desk
A. 6 inches
B. 11 inches
C. 2 feet
D. 2 yards

9)

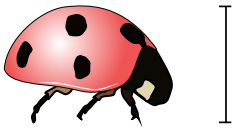

Bug
A. 3 yards
B. 3 inches
C. 1 foot
D. 1 inch

Answers

1. C
2. B
3. C
4. D
5. D
6. D
7. C
8. C
9. D

1-9	89	78	67	56	44	33	22	11	0